NAME _____ **DATE** _____

Find the Match Sheet 1

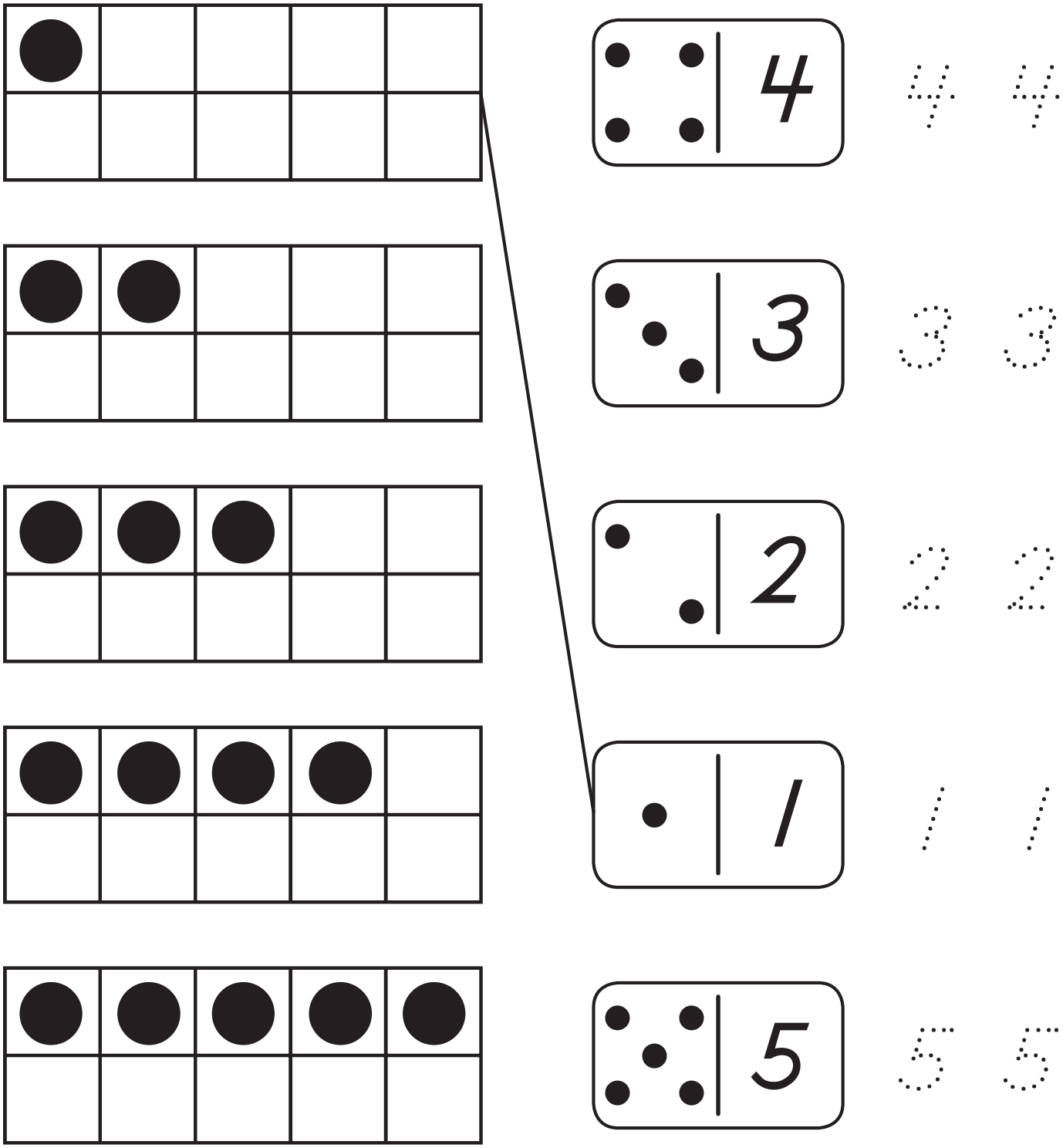

Draw a line to match the ten frame to the domino with the same number of dots. Trace the numbers.

NAME _____ **DATE** _____

Find the Match Sheet 2

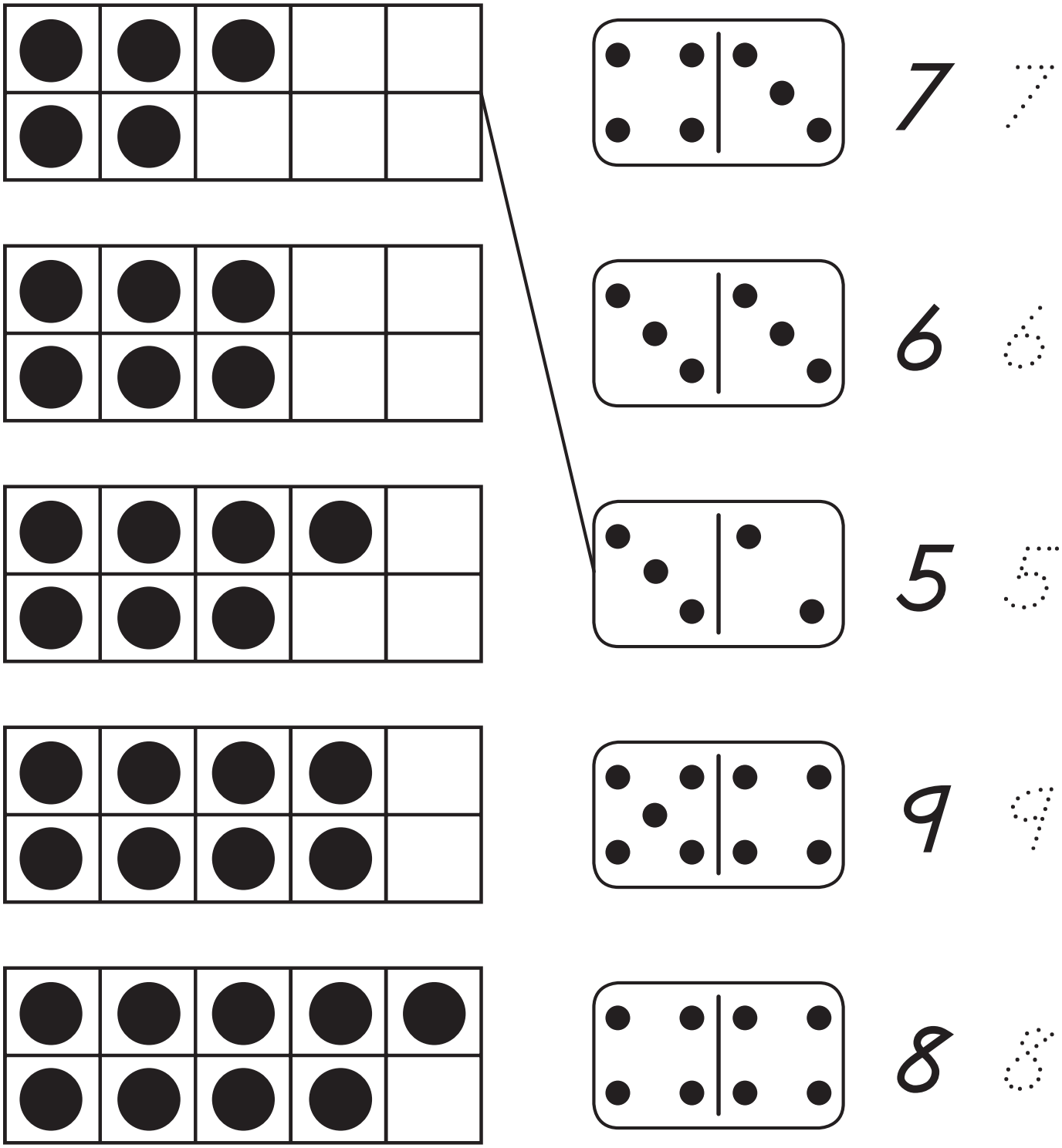

Draw a line to match the ten frame to the domino with the same number of dots. Trace the numbers.

© The Math Learning Center

NAME _____ **DATE** _____

How Many? Sheet 2

Use the numbers to help solve the problems below.

0 1 2 3 4 5 6 7 8 9 10

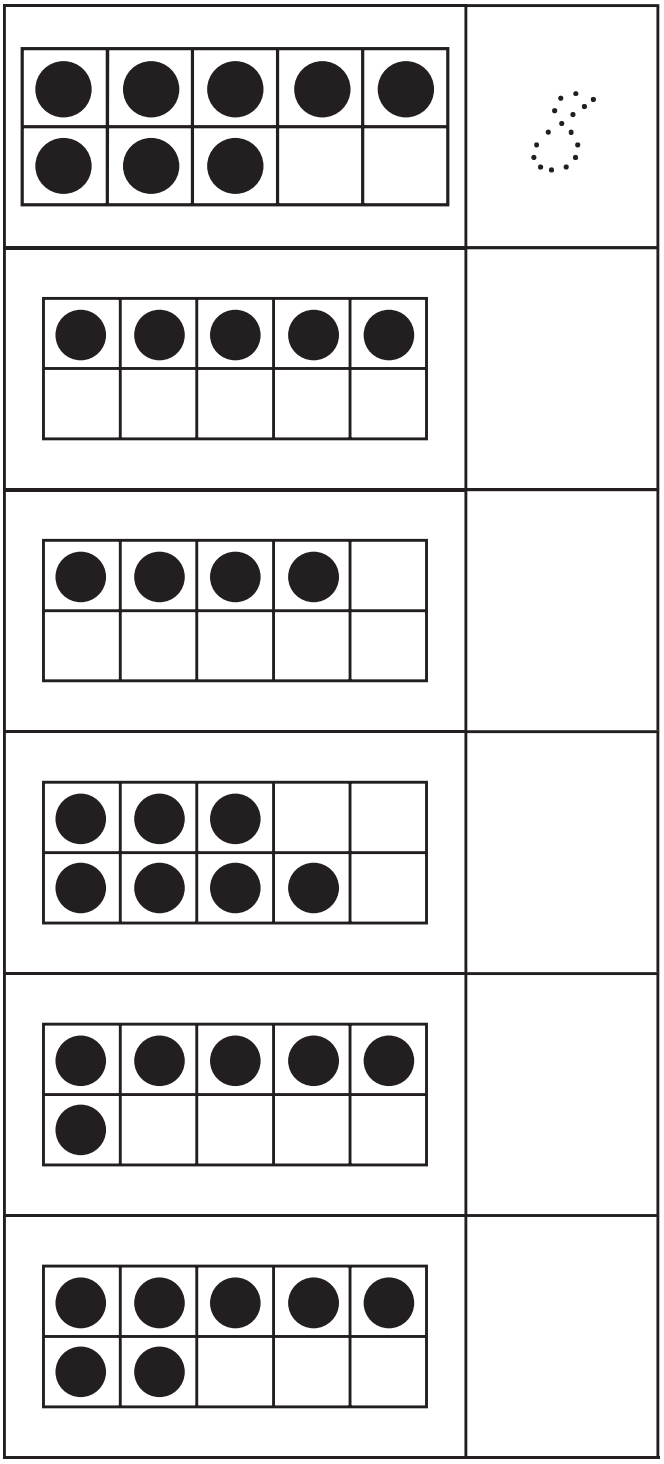

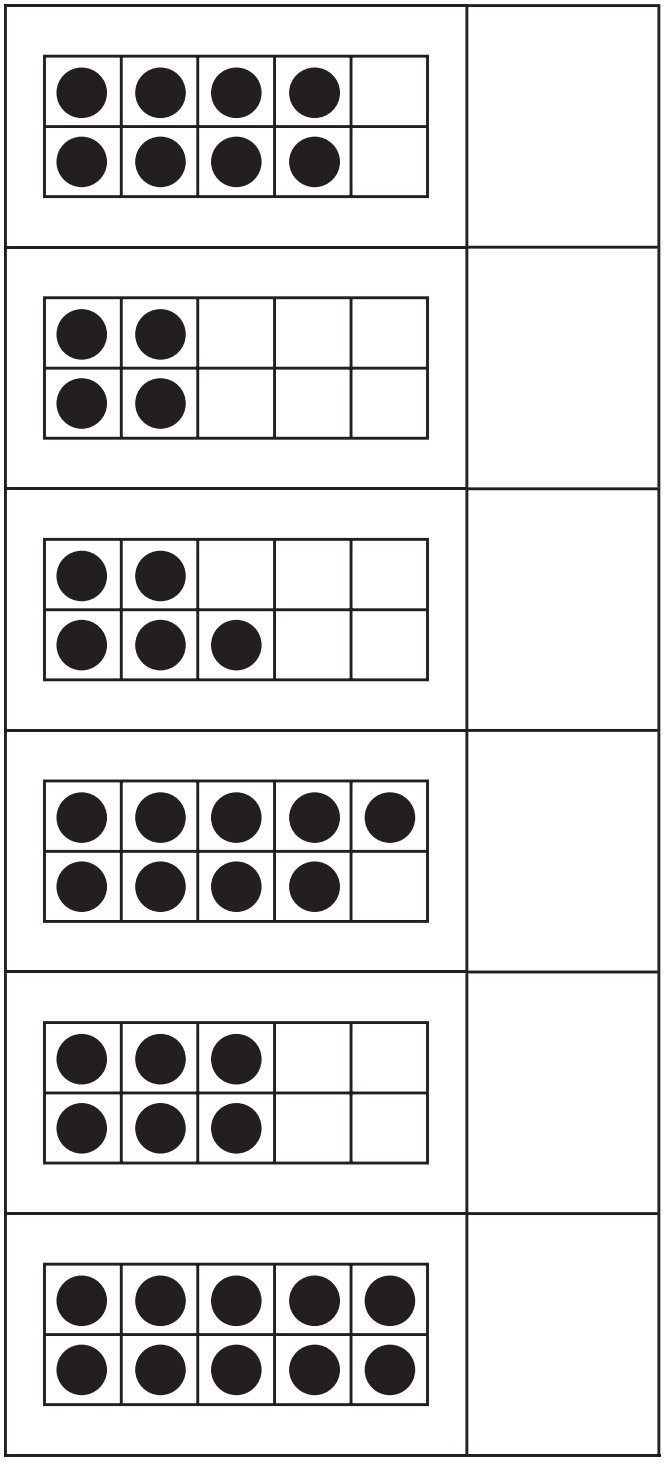

Count the number of dots and record the number.

© The Math Learning Center

NAME _____ **DATE** _____

Can You Find the Match?

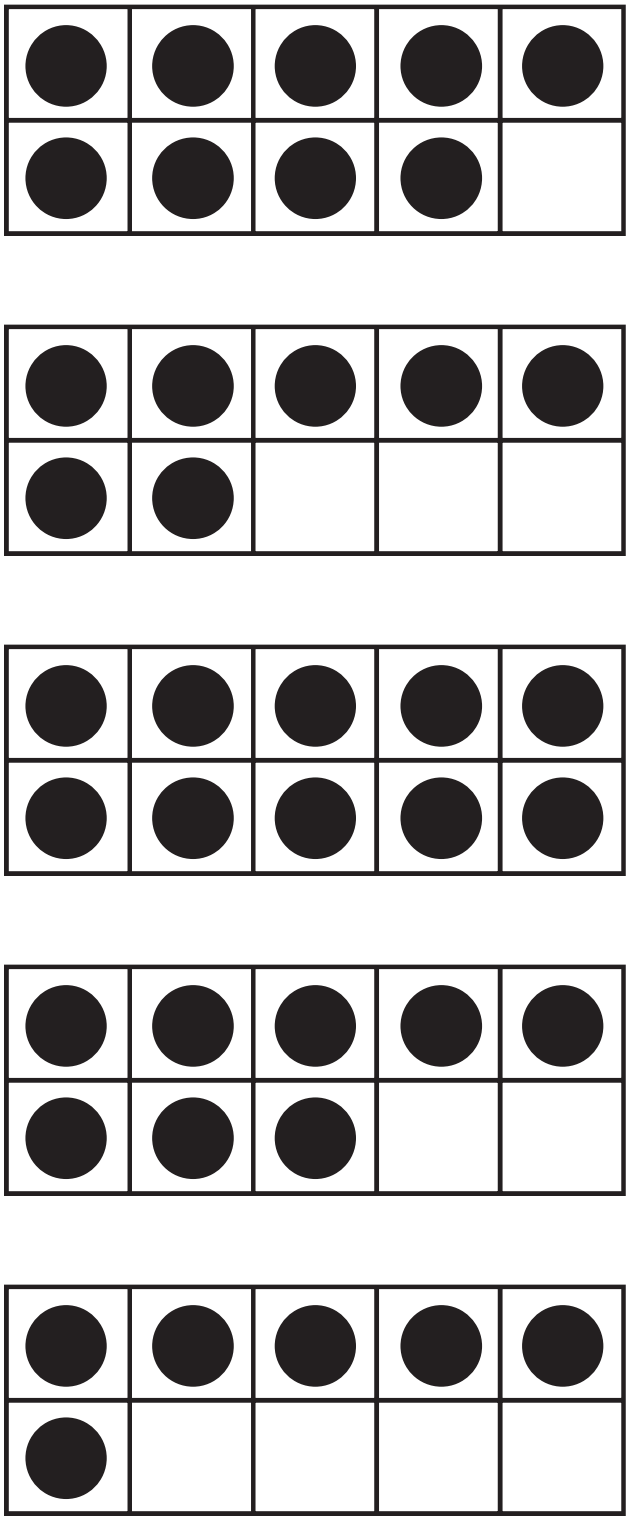

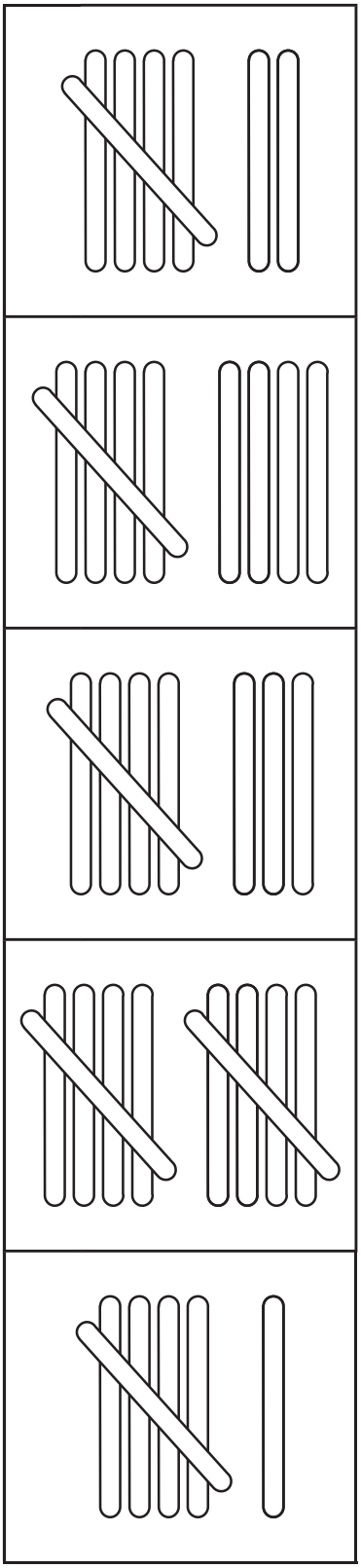

Draw a line from the ten frame to the tally sticks that match.

NAME _____ DATE _____

Put Them in Order

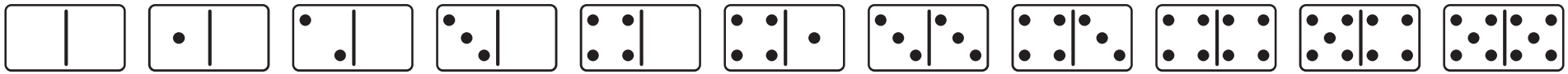

Use the numbers and dominoes to help with the problems below.

0 1 2 3 4 5 6 7 8 9 10

Trace the numbers. Then write them again in order from least to most.

5 6 4 4 5 6	3 1 2 _____ _____ _____
8 6 7 _____ _____ _____	10 8 9 _____ _____ _____
4 2 3 _____ _____ _____	7 9 8 _____ _____ _____

© The Math Learning Center

NAME _____ **DATE** _____

Dots 11–15

Count the dots in each double ten frame. Trace the numbers.

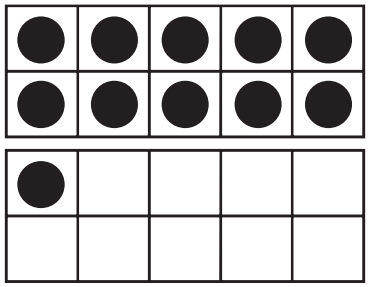

11 11 11

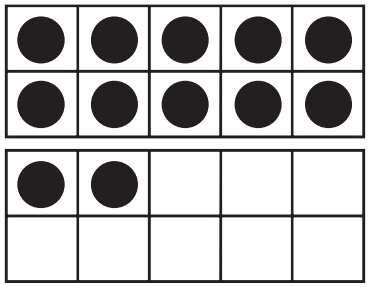

12 12 12

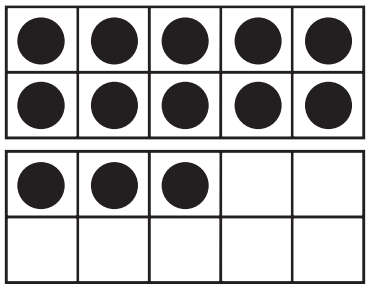

13 13 13

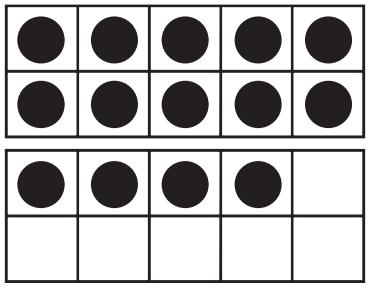

14 14 14

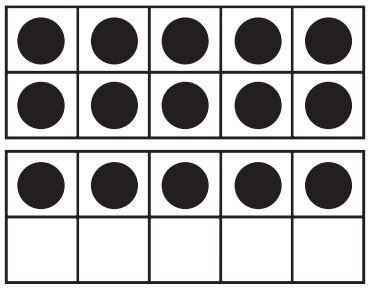

15 15 15

© The Math Learning Center

NAME _____ **DATE** _____

Dots 16–20

Count the dots in each double ten frame. Trace the numbers.

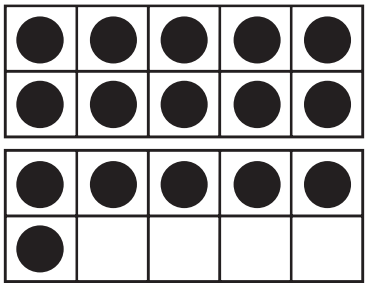

16 16 16

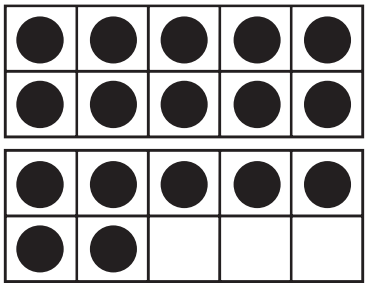

17 17 17

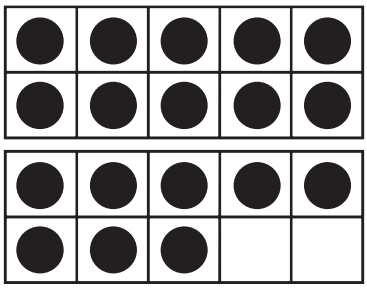

18 18 18

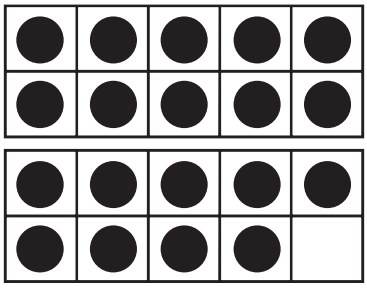

19 19 19

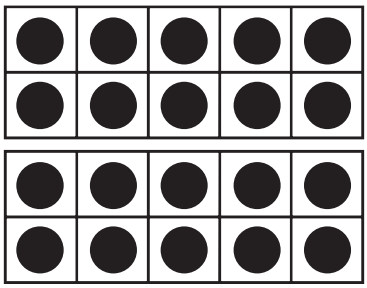

20 20 20

© The Math Learning Center

NAME _____ **DATE** _____

Tens & Ones How Many?

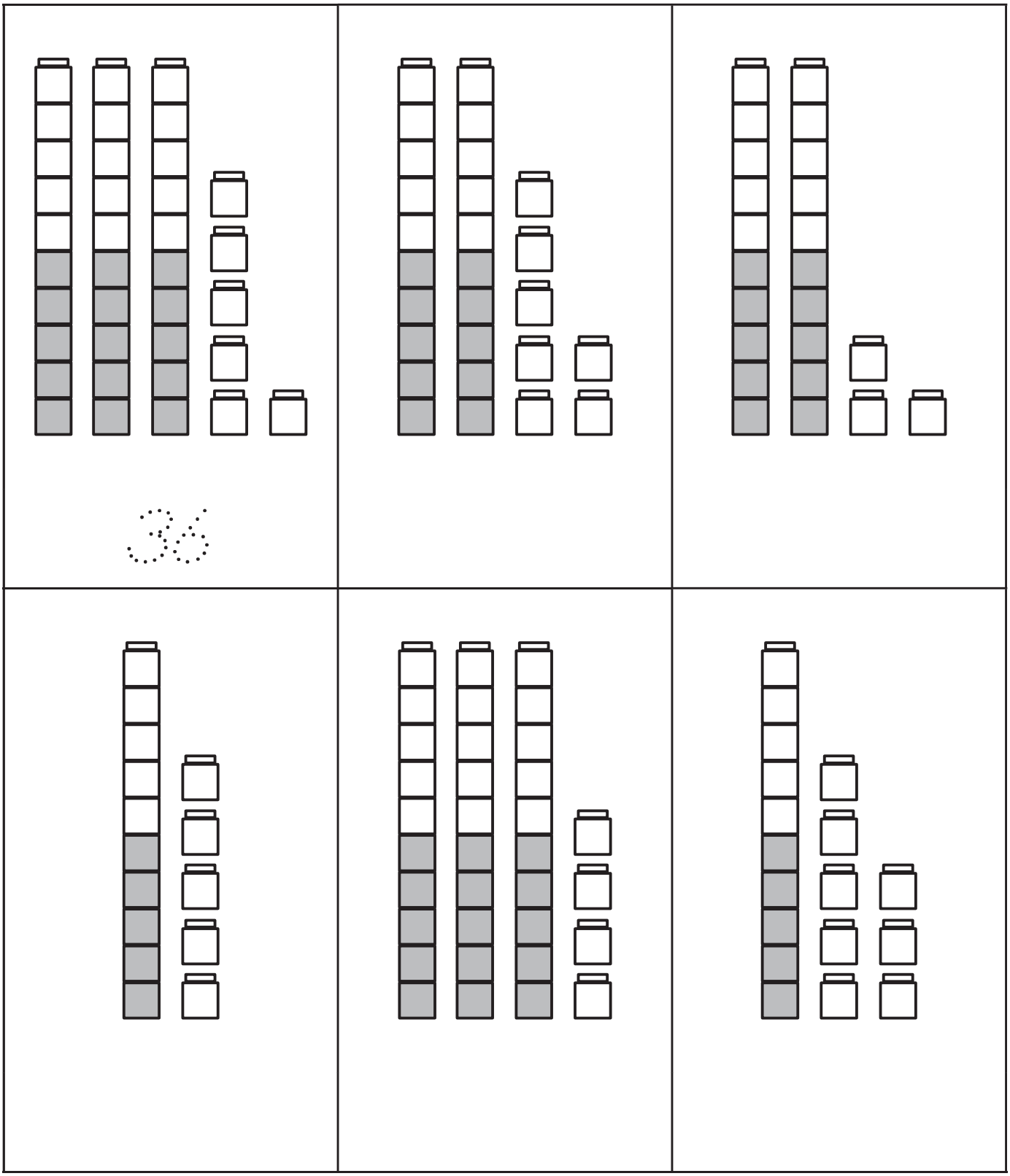

How many cubes in each set? Write the number to show.

NAME _____ **DATE** _____

Counting By Fives Sheet 2

1 Trace each number.

5 10 15 20 25

30 35 40 45 50

2

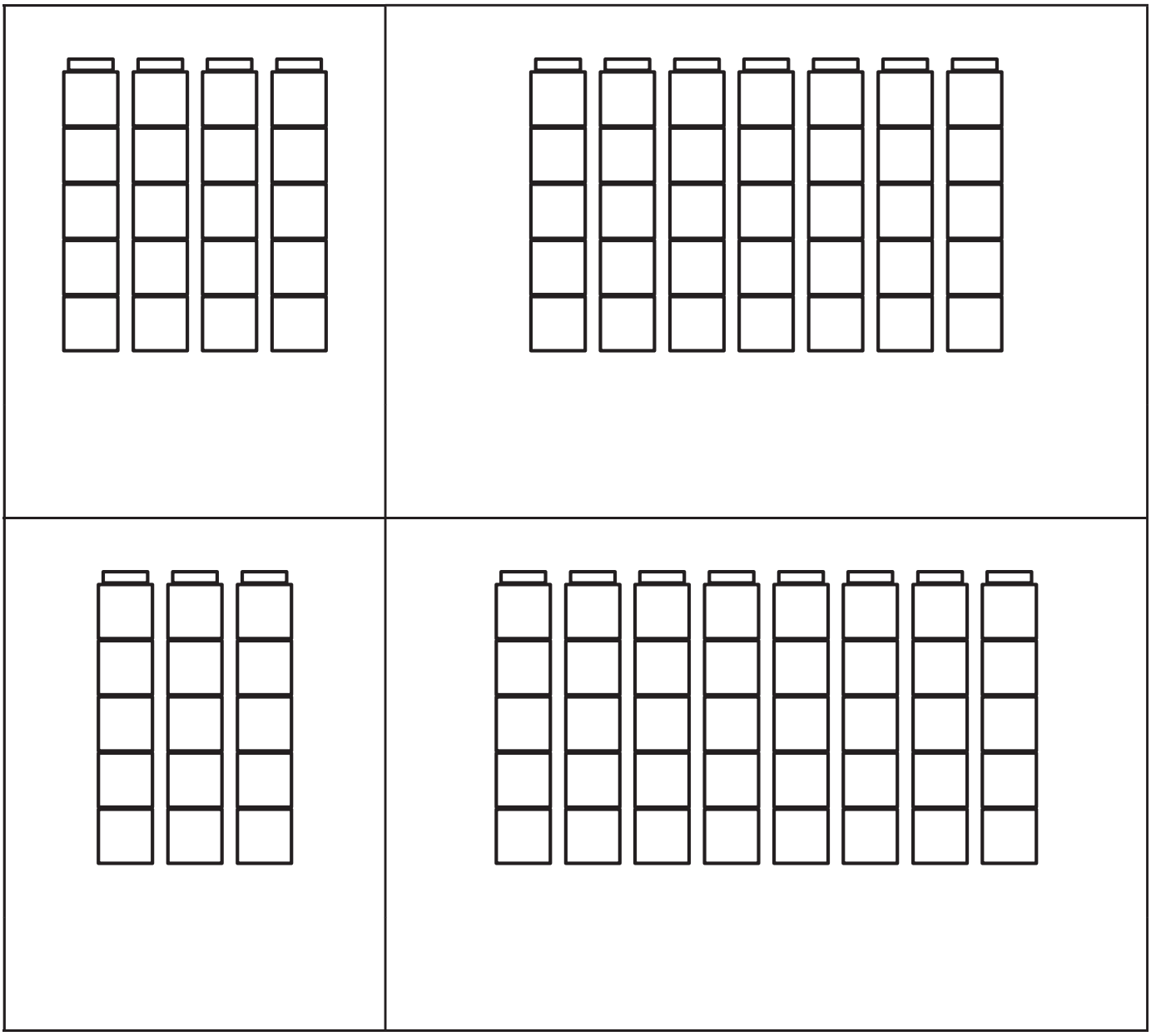

How many cubes in each set? Write the numbers.

© The Math Learning Center

NAME _____ DATE _____

Counting By Tens

1 Trace each number.

10 20 30 40 50 60 70 80

2 How many cubes?

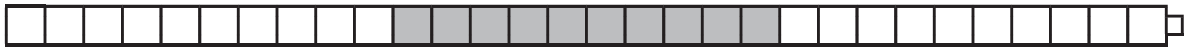	30
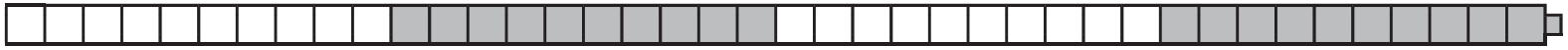	
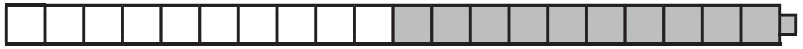	
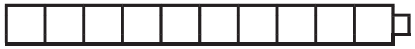	

© The Math Learning Center