NAME _____ **DATE** _____

Which Is Longer? Which Is Shorter?

1

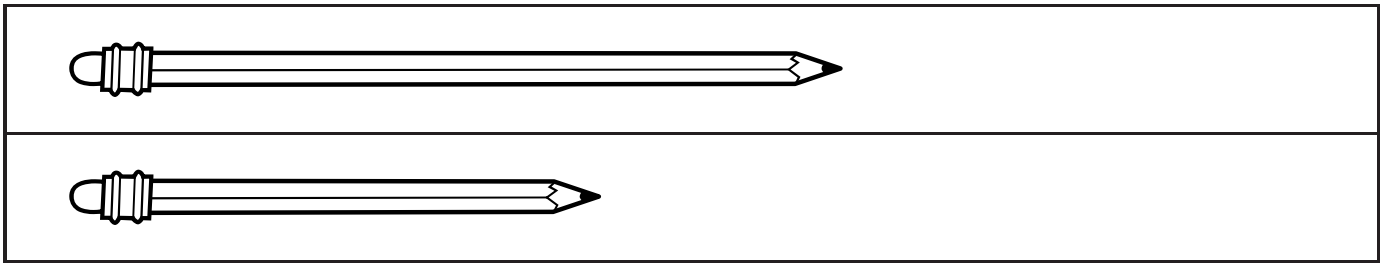

Draw a red X on the longer pencil. Color the shorter pencil green.

2

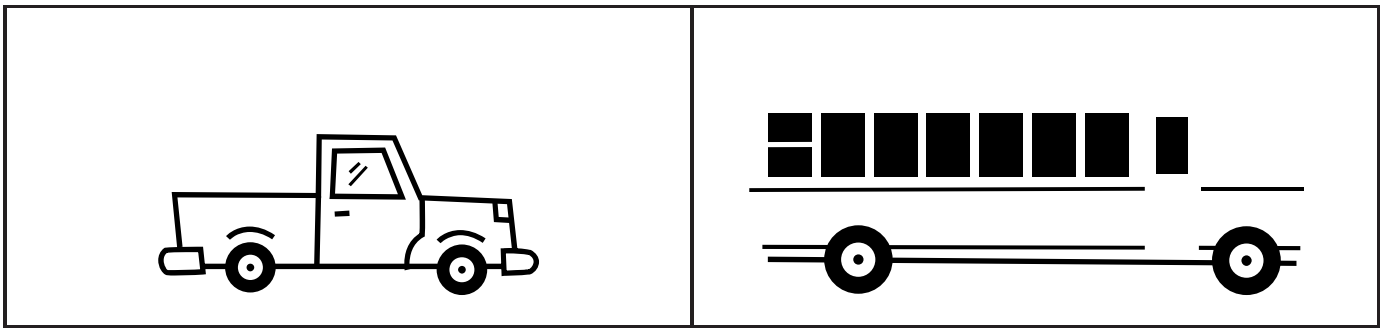

Color the longer vehicle yellow. Draw a circle around the shorter vehicle.

3

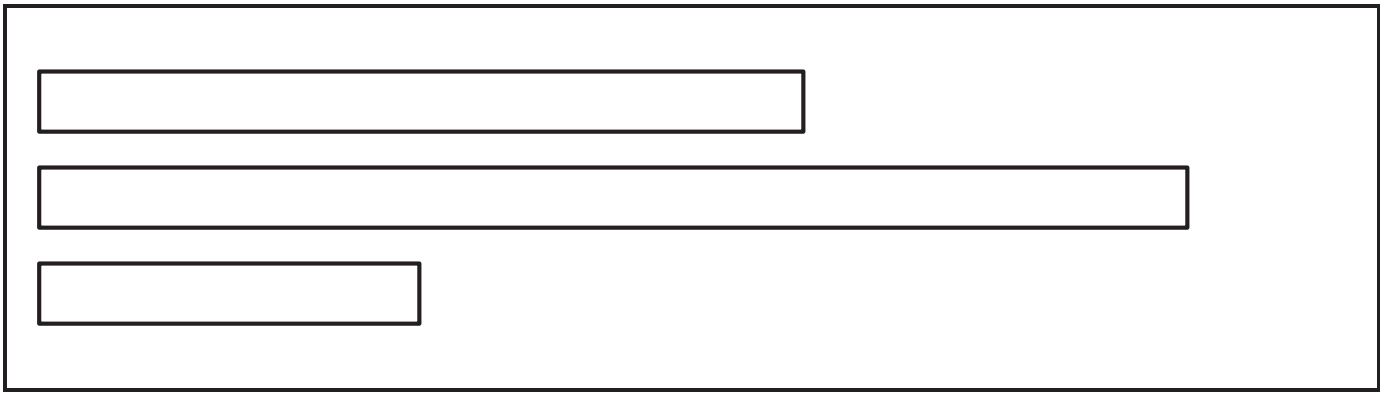

Color the longest ribbon blue. Color the shortest ribbon red.

© The Math Learning Center

NAME _____ **DATE** _____

Comparing Pennies: 0 1 2 3 4 5

1 How many pennies are there in each hand? Write the number to show. Draw a blue X on the hand with fewer pennies.

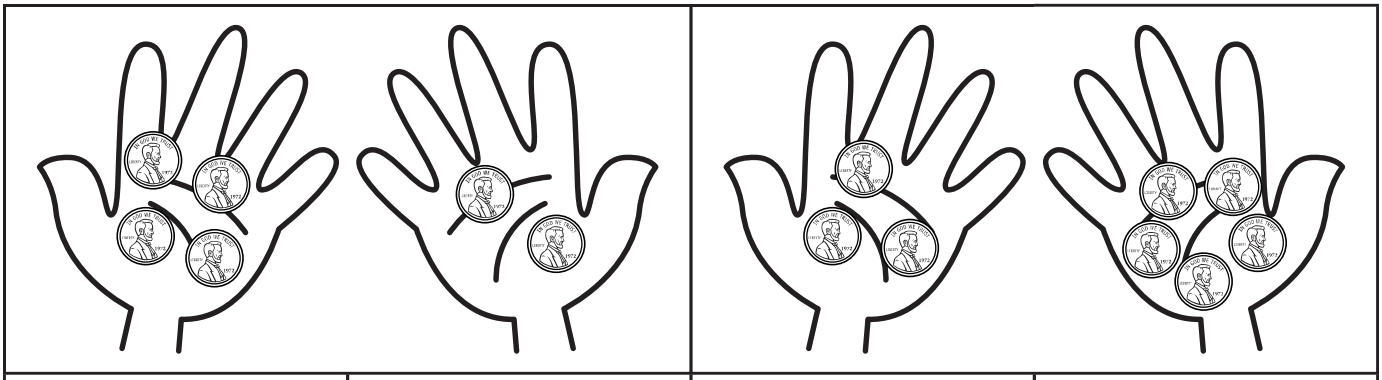

Pennies	Pennies	Pennies	Pennies
4	2		

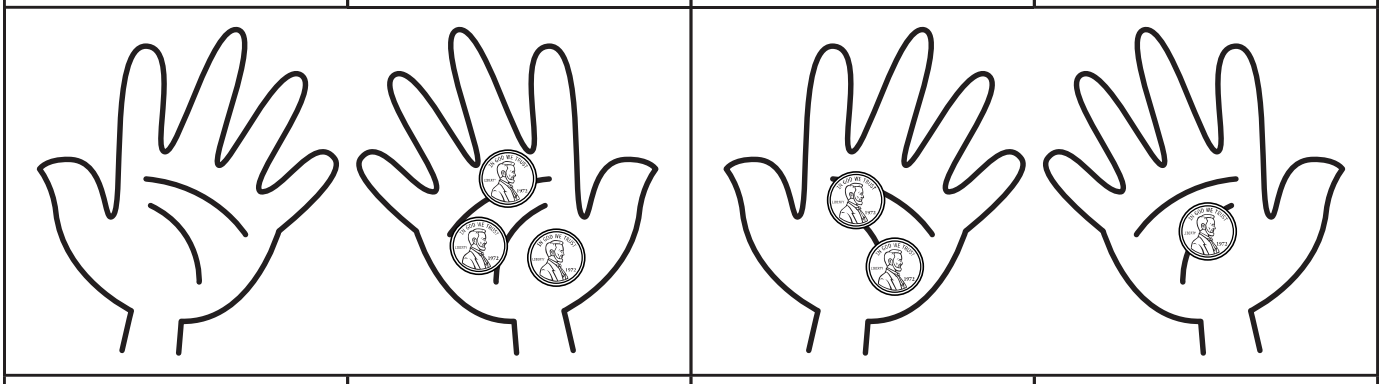

Pennies	Pennies	Pennies	Pennies

2

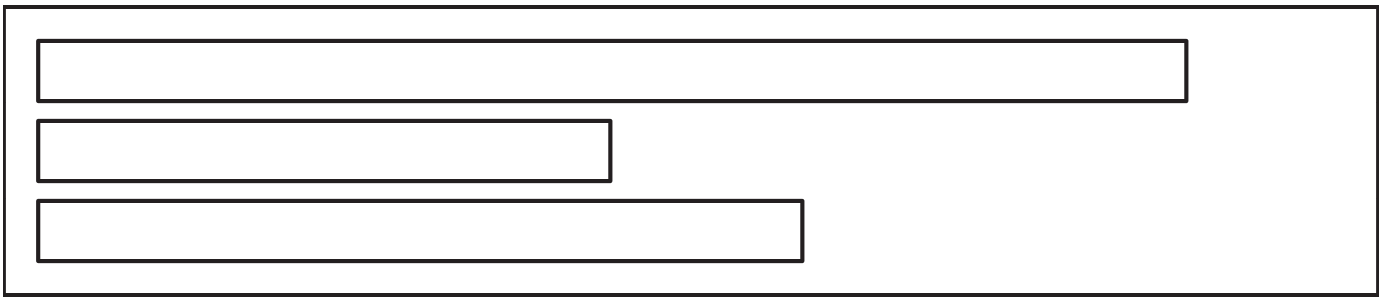

Color the longest ribbon green. Color the shortest ribbon brown.

© The Math Learning Center

NAME _____ **DATE** _____

Count & Compare Pennies

Count the pennies in each frame. Write how many there are. Then draw lines to the words to show which frame has more and which frame has less.

1

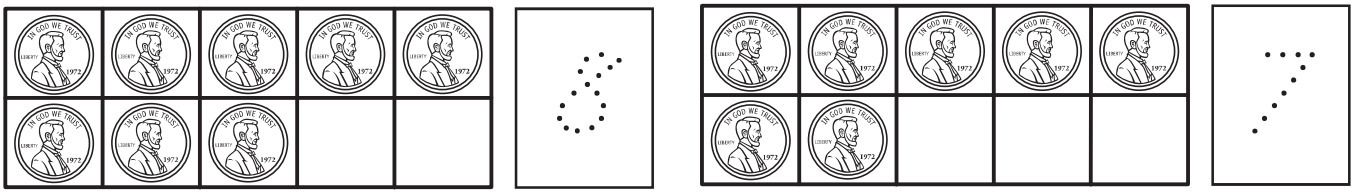

less **more**

2

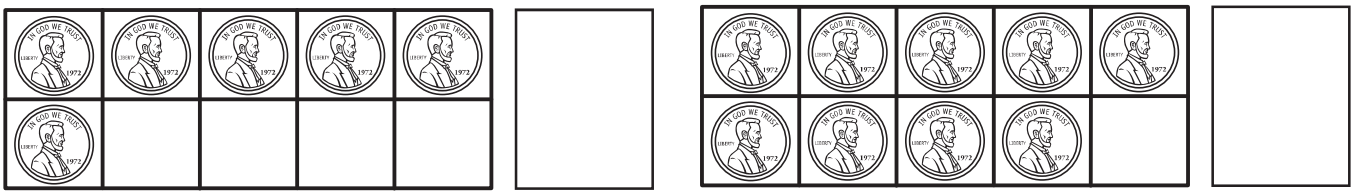

less **more**

3

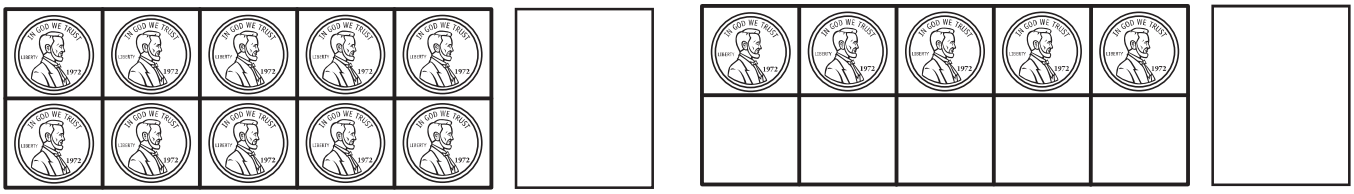

less **more**

© The Math Learning Center

© The Math Learning Center

NAME _____ DATE _____

The Frog Jumping Contest

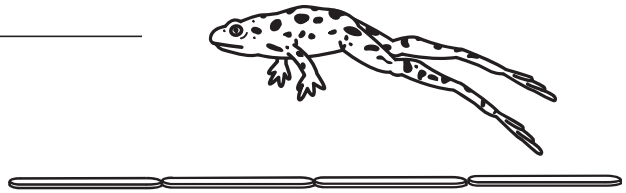

1 Freddy Frog is practicing for the big frog jump contest. Color in the boxes to show how far he jumped each time.

1st Jump: 8 sticks

1	2	3	4	5	6	7	8	9	10	11	12	13

2nd Jump: 12 sticks

1	2	3	4	5	6	7	8	9	10	11	12	13

3rd Jump: 9 sticks

1	2	3	4	5	6	7	8	9	10	11	12	13

2 Which one was his longest jump? (Circle one.) 1st 2nd 3rd

3 Which one was his shortest jump? (Circle one.) 1st 2nd 3rd